Name : _____

Sheet 1

Counting to 20

Count the number of objects in each section, and circle the correct number.

1)

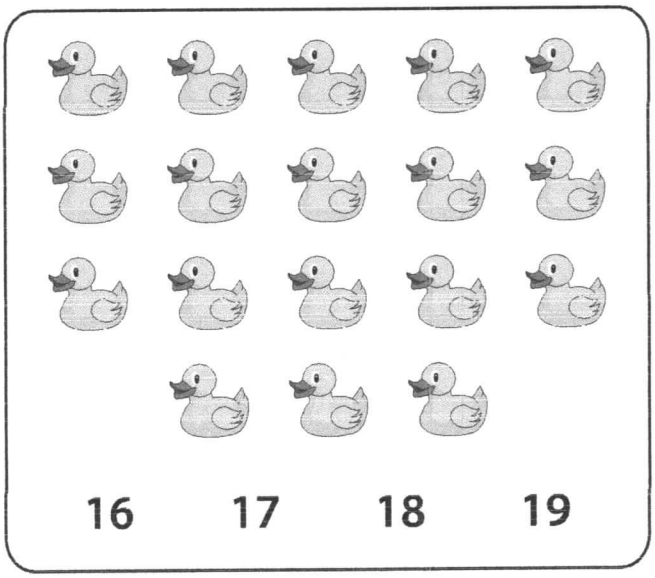

2)

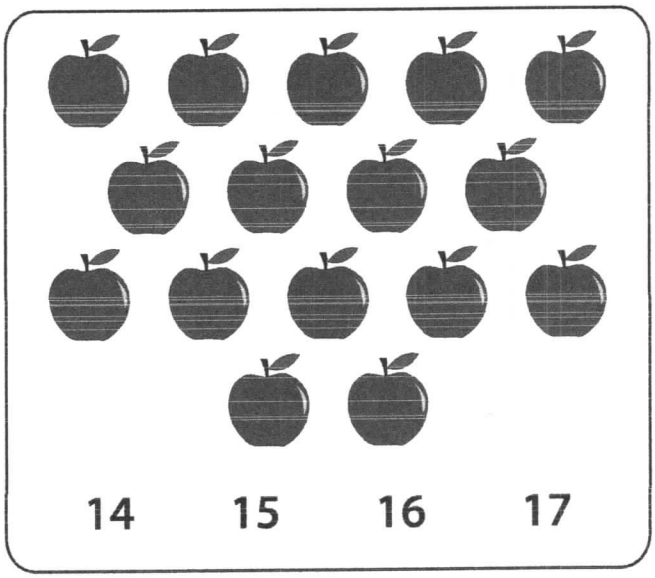

3)

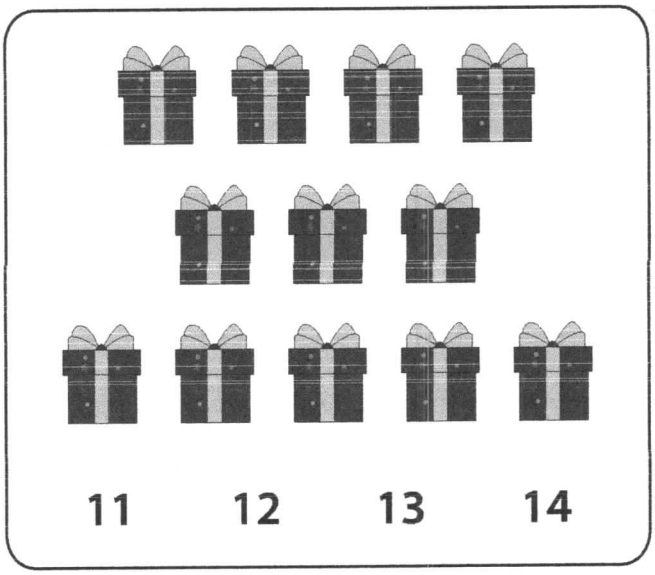

4)

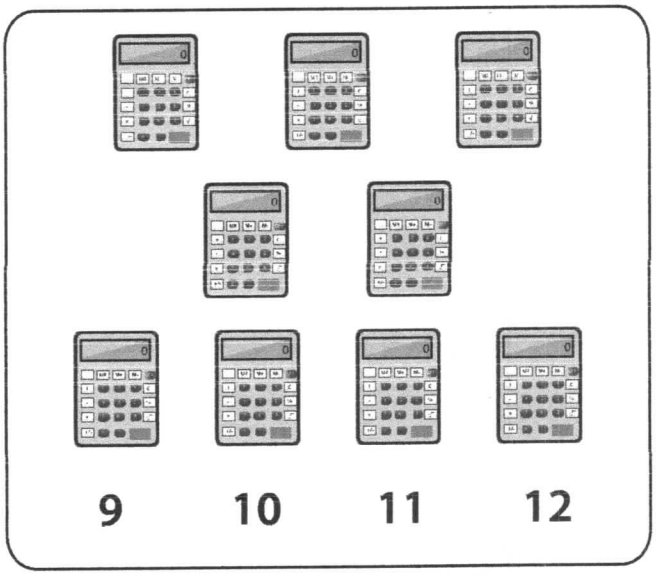

5)

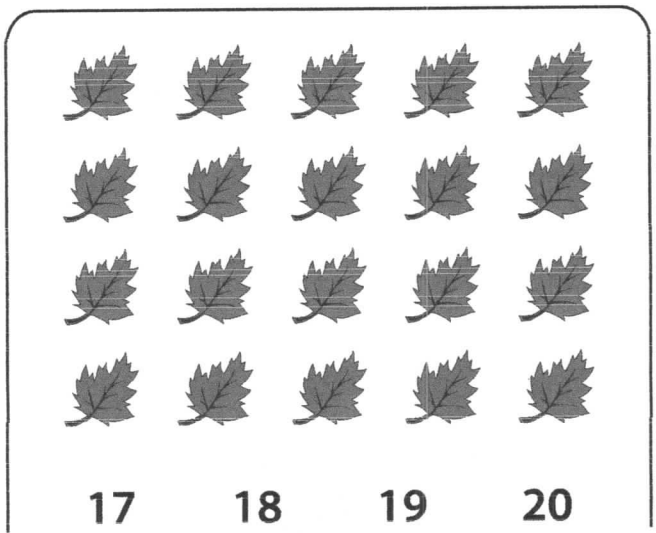

6)

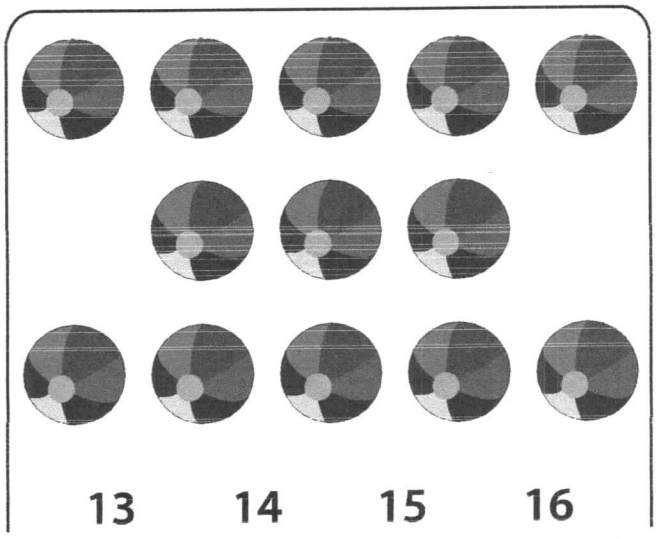